PRAVA U RAVNI

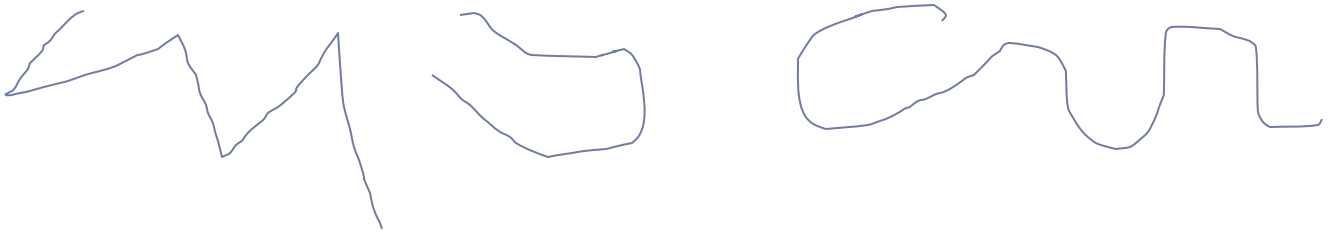

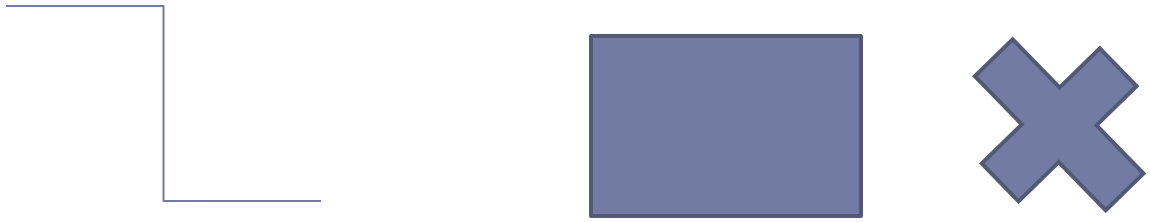

JU OŠ “Dobroševići”

Učiteljica:Bašić Edina

PRAVA U RAVNI

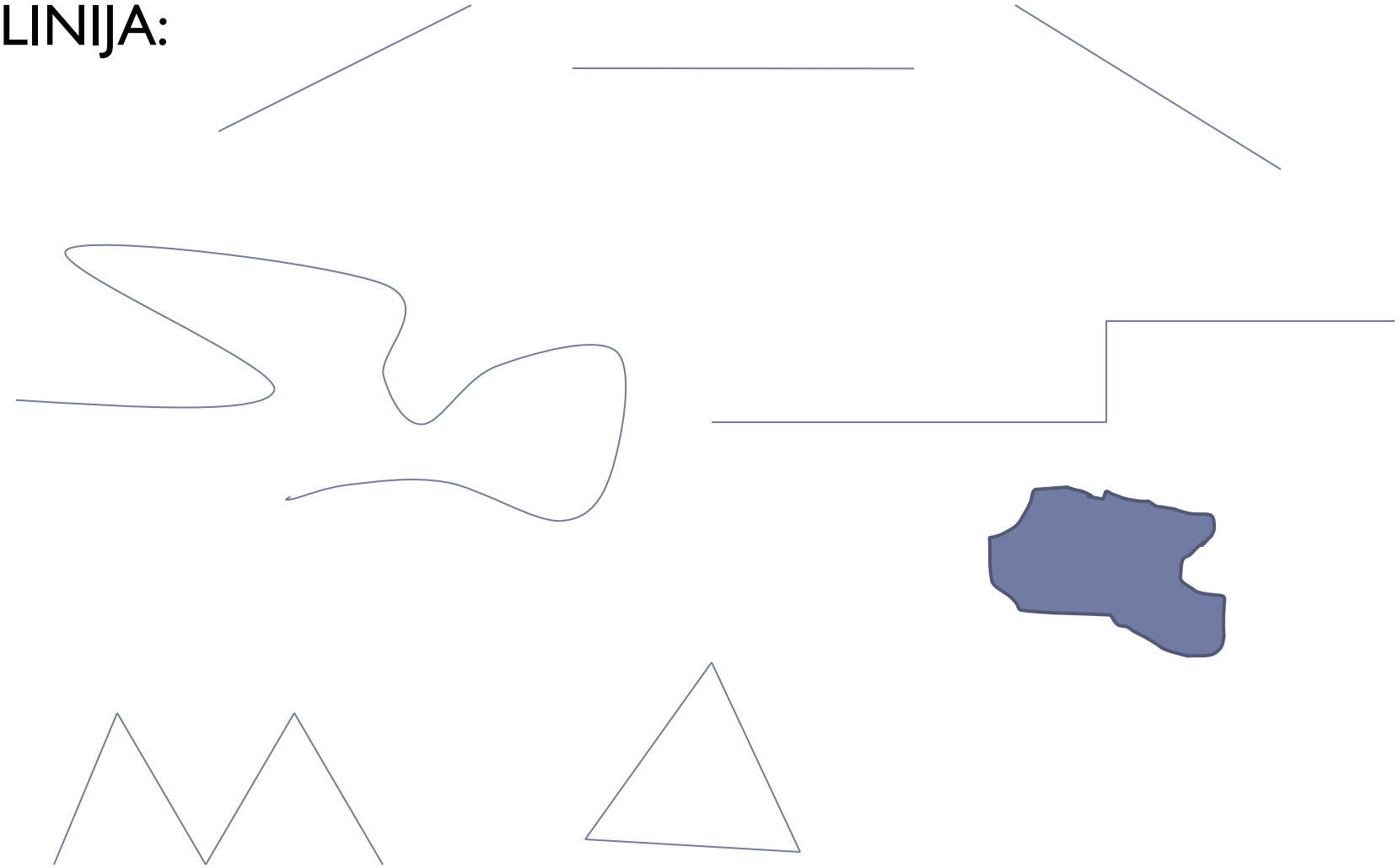

LINIJA:

Odnos pravih u ravni

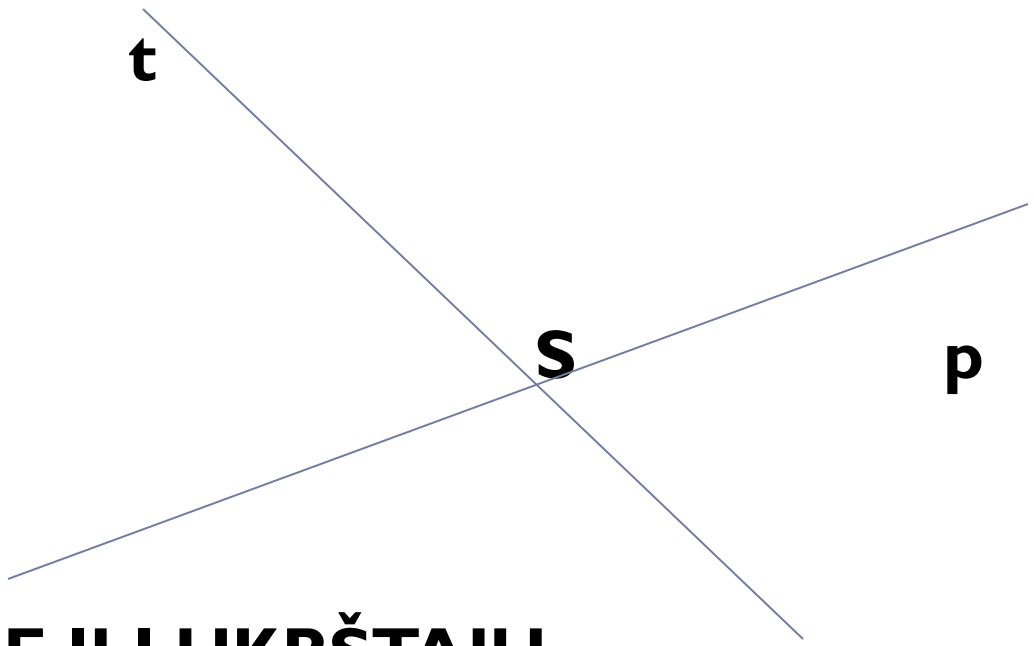

SIJEKU SE ILI UKRŠTAJU

UKRŠTENE PRAVE

TAČKA S JE SJECIŠTE ILI PRESJEČNA TAČKA

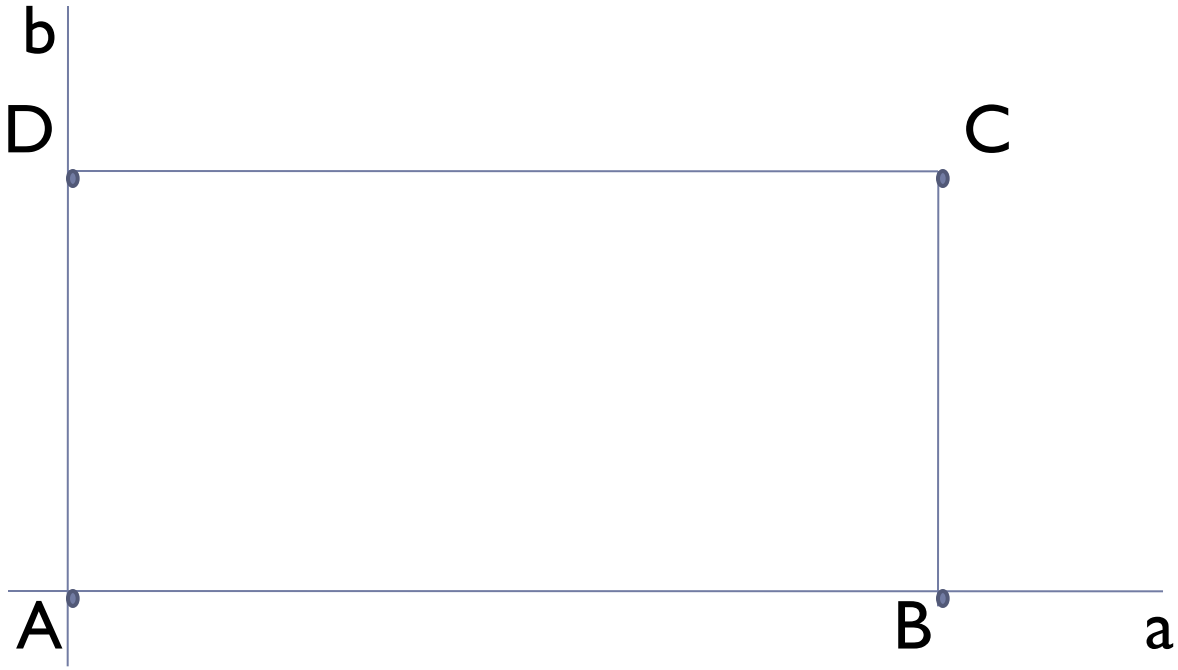
b
D
C
A
B
a

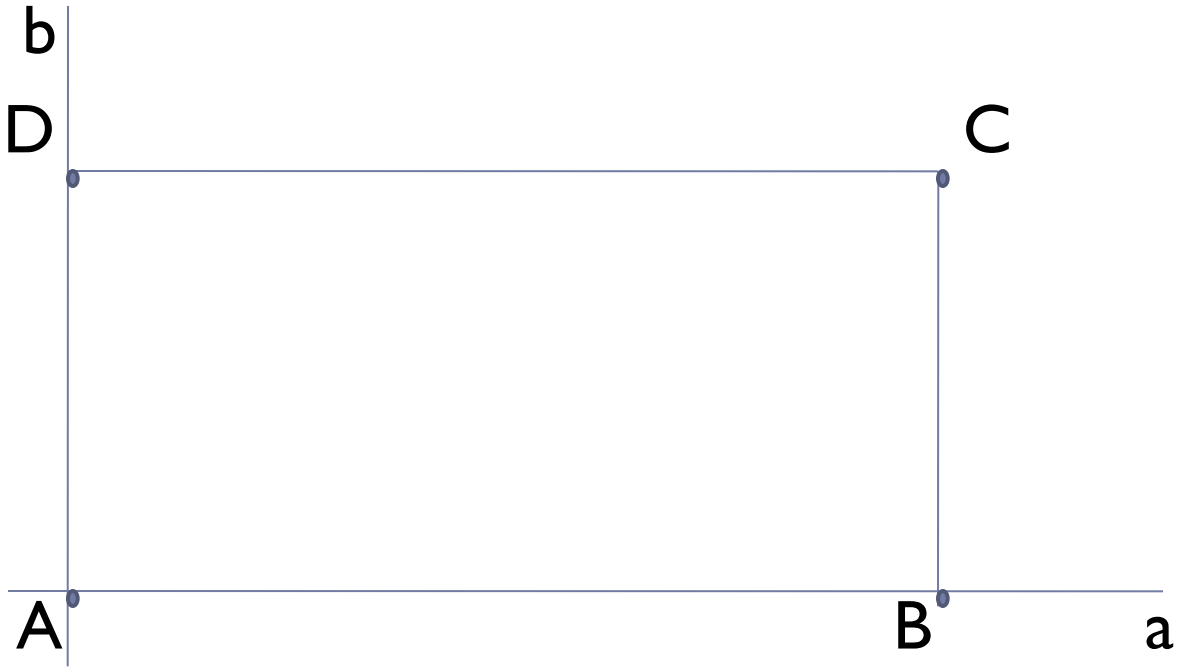

Za prave a i b kažemo da su međusobno okomite.

Zajednička tačka im je tačka A.

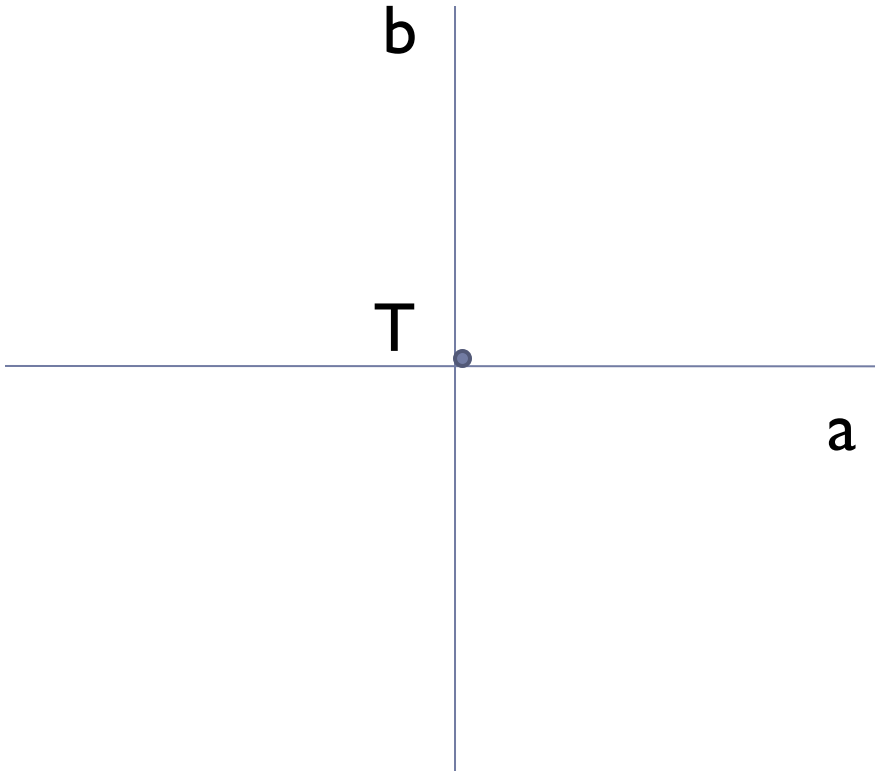
b
T
a

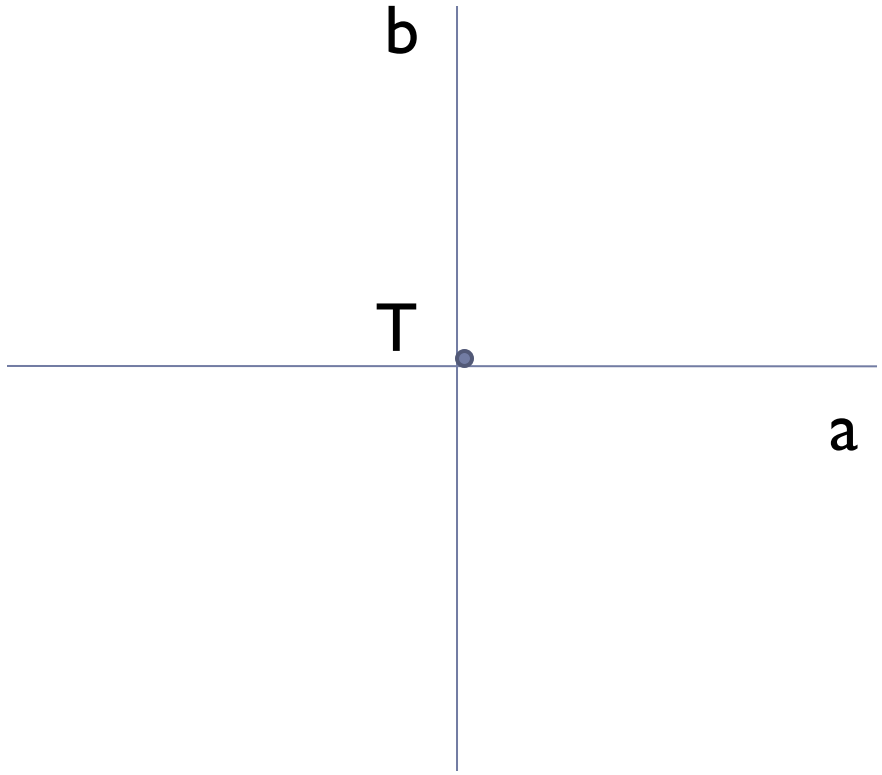

- Prava b je okomita na pravu a.
- To zapisujemo matematičkim simbolom $\perp$

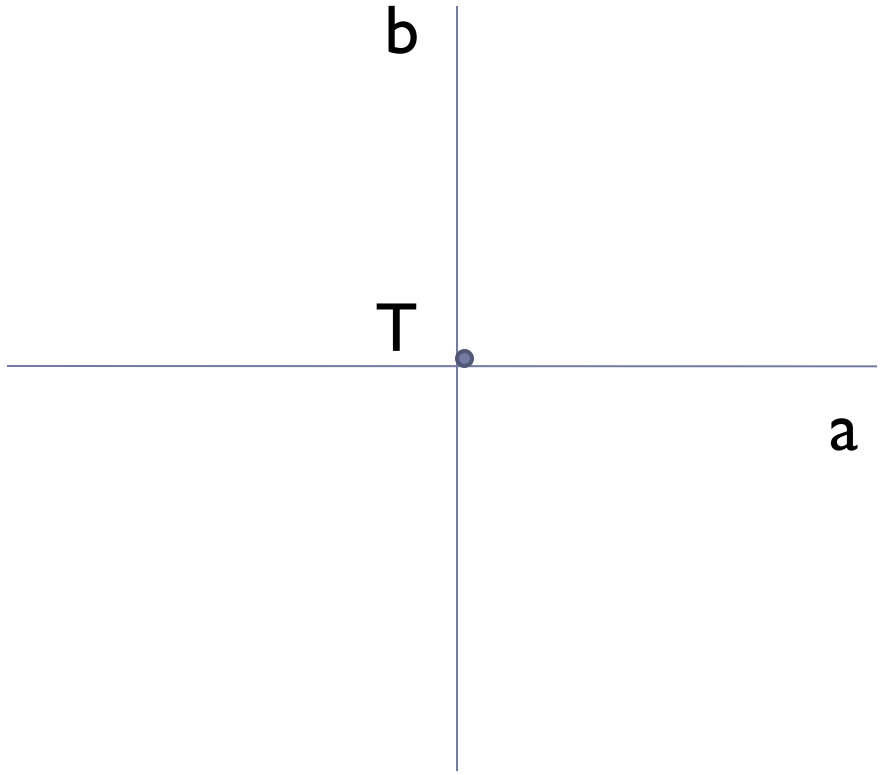

- Prava b je okomita na pravu a.
- To zapisujemo matematičkim simbolom koji se čita "je okomit". Dakle, b ⊥ a , pa je onda i a ⊥ b.

BEZ ALATA NEMA NI ZANATA

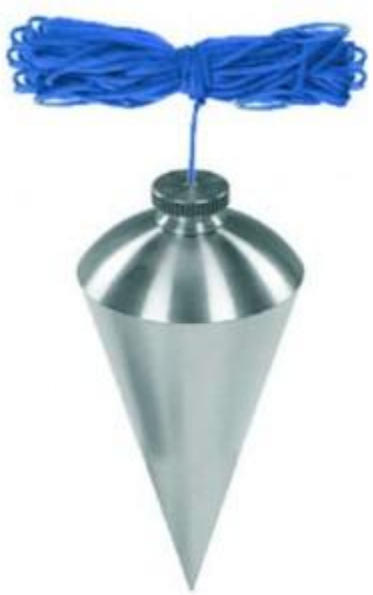

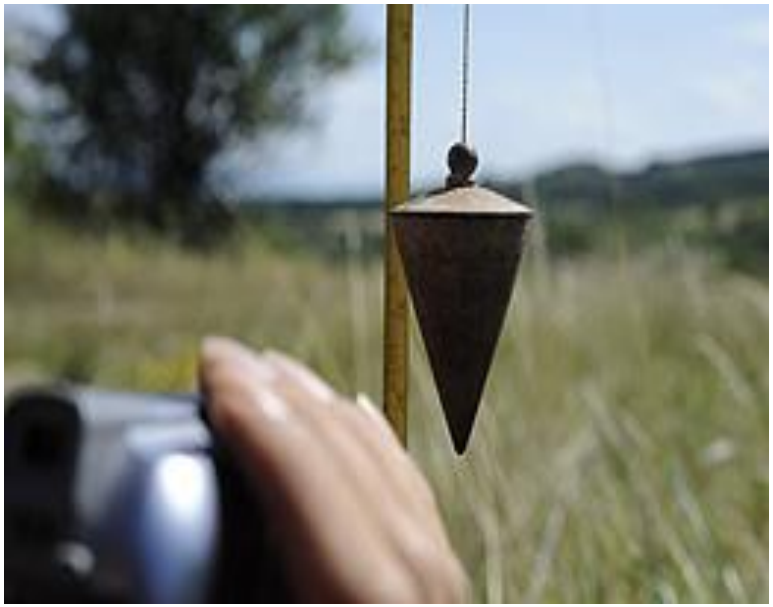

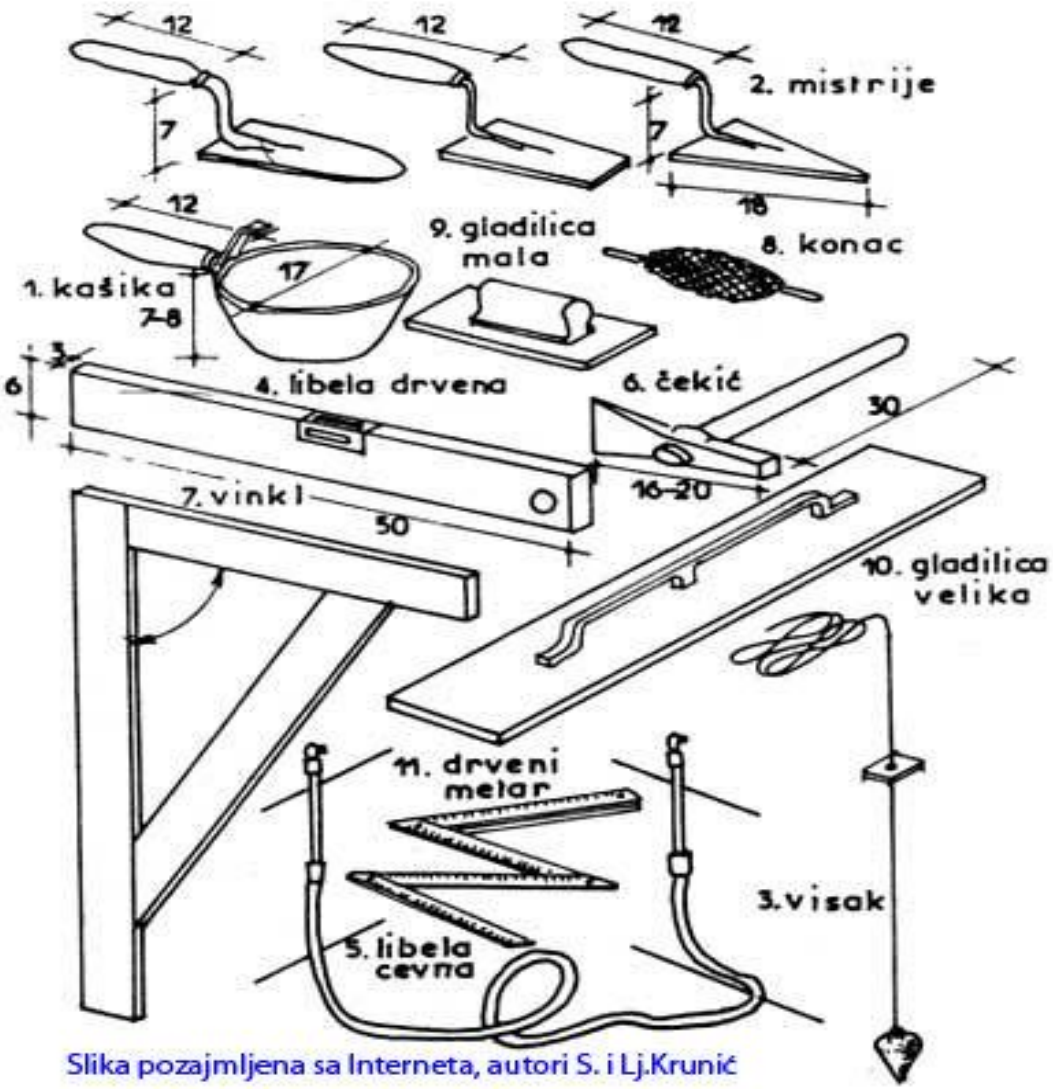

Slika pozajmljena sa Interneta, autori S. i Lj.Krunić

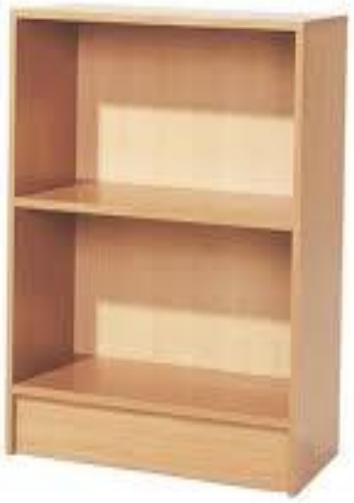

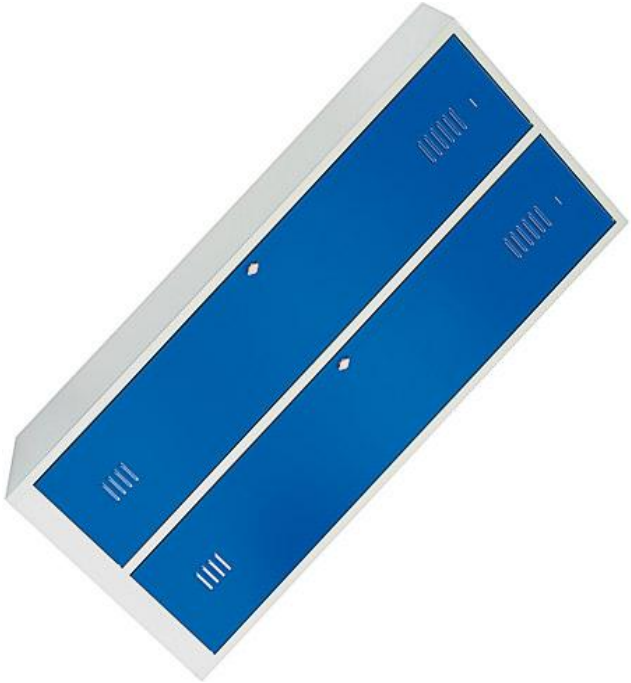

MATEMATIKA JE SVUDA OKO NAS

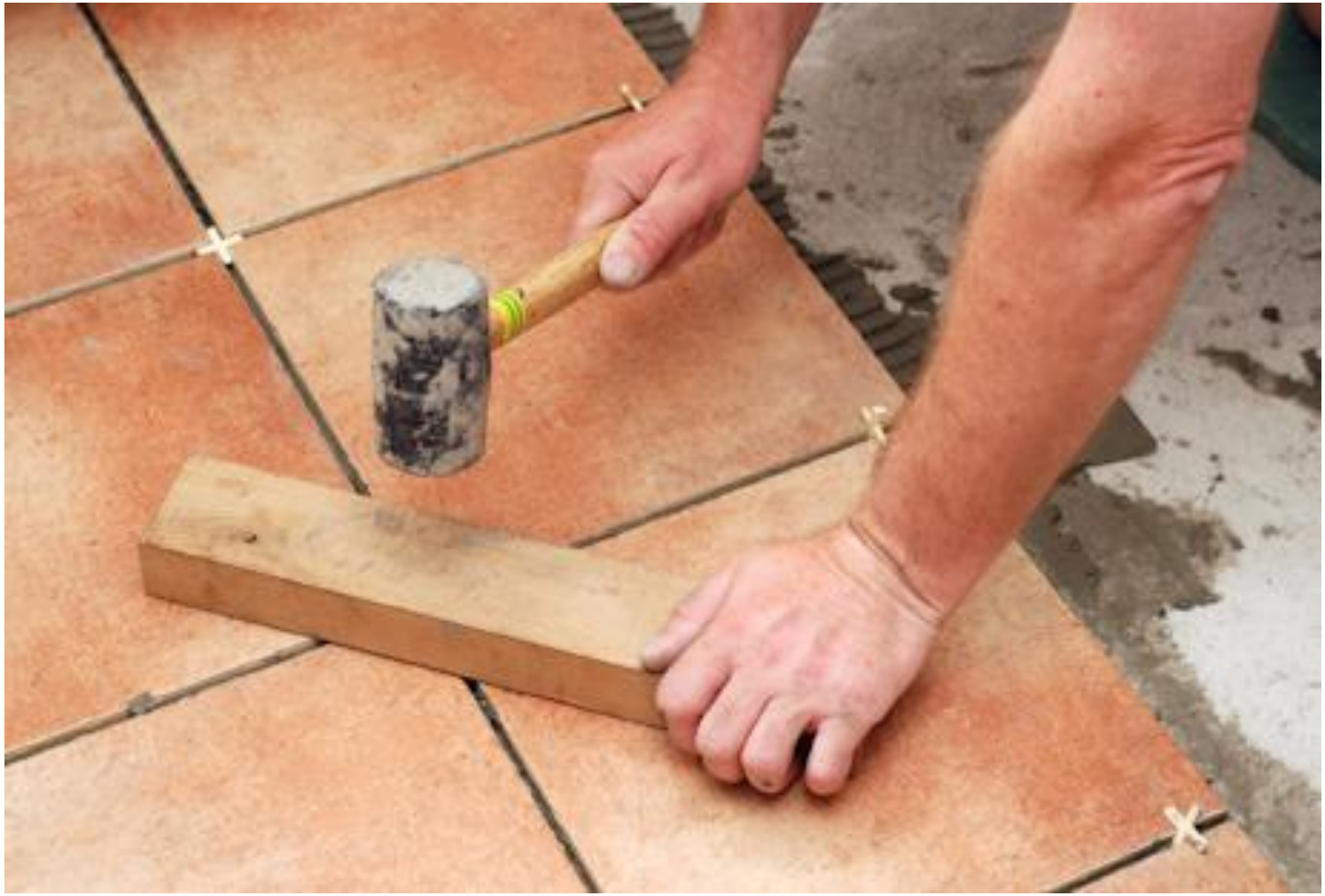

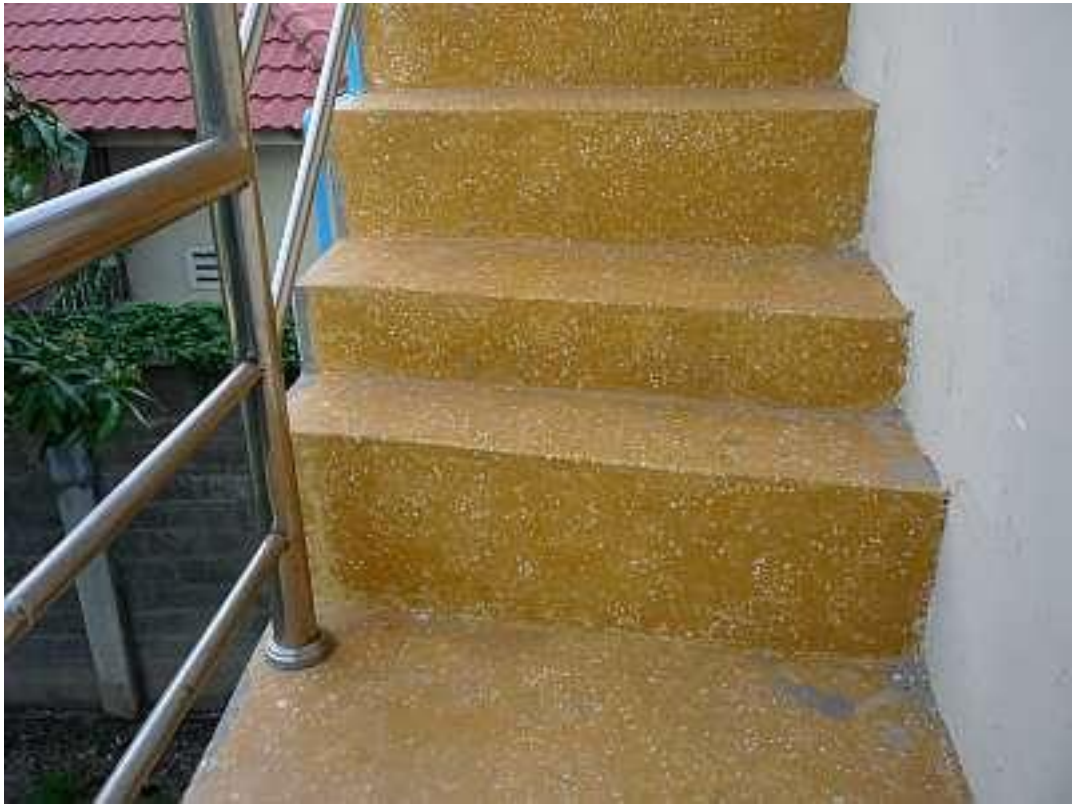

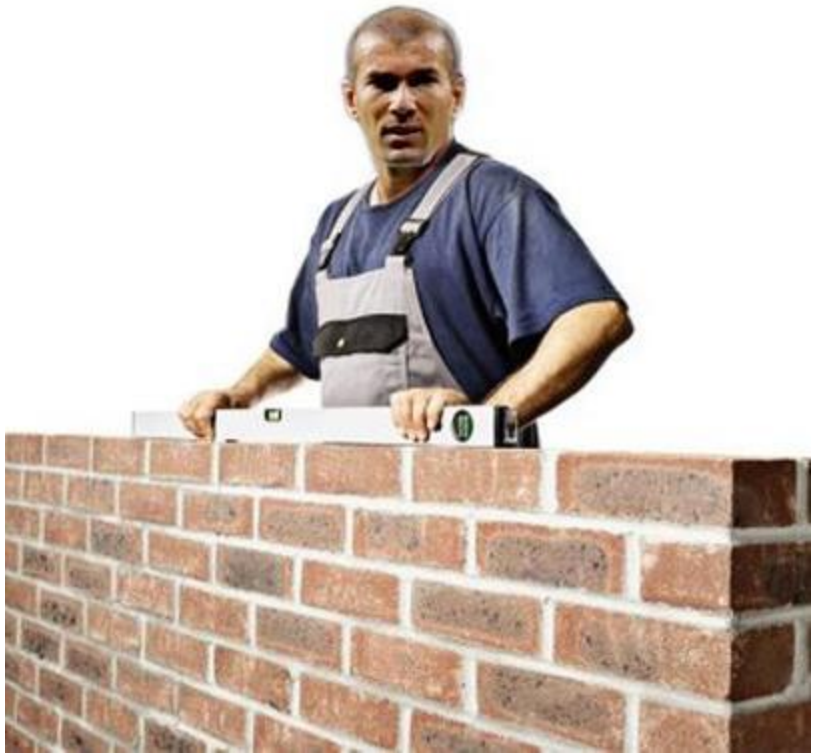

- CRTANJE OKOMITE PRAVE

Crtanje okomite prave

2.

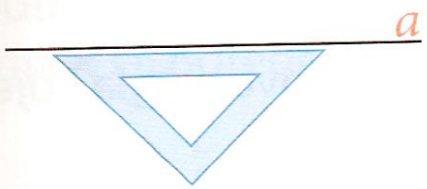

Naučite crtati normalne prave.
Zadana je prava *a*. Nacrtajmo pravu *b* koja je normalna na pravu *a*.

Crtamo ovako:

1.

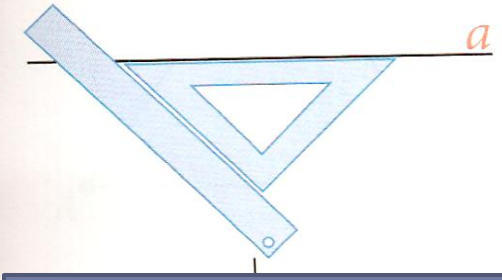

Prislonimo najdužu stranicu trougla uz pravu *a*.

Crtanje okomite prave

2.

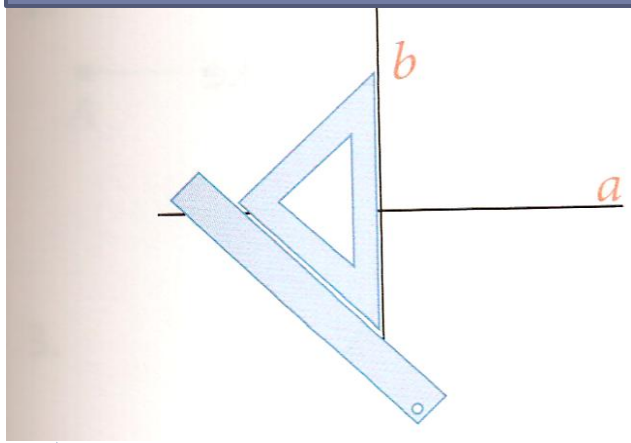

Položimo linijar uz drugu stranicu trougla.

Crtanje okomite prave

3. Pridržavamo linijar da se ne pomakne, a zatim okrenemo trougao, te mu treću stranicu prislonimo uz linijar.
Zatim nacrtamo pravu *b* uz najdužu stranicu trougla.
Nacrtana prava *b* normalna je na pravu *a*.

Crtanje okomite(normalne) prave

2.

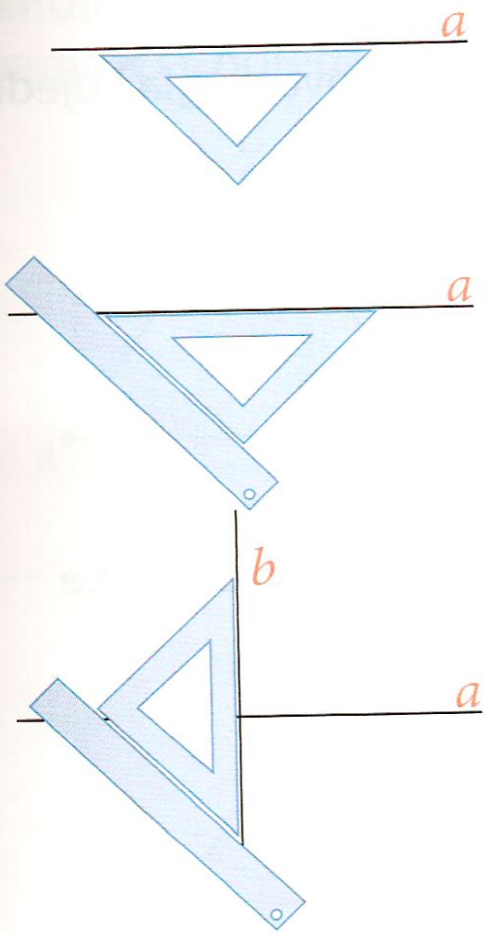

Naučite crtati normalne prave.
Zadana je prava *a*. Nacrtajmo pravu *b* koja je normalna na pravu *a*.

Crtamo ovako:

1. Prislonimo najdužu stranicu trougla uz pravu *a*.
2. Položimo linijar uz drugu stranicu trougla.
3. Pridržavamo linijar da se ne pomakne, a zatim okrenemo trougao, te mu treću stranicu prislonimo uz linijar.
   Zatim nacrtamo pravu *b* uz najdužu stranicu trougla.
   Nacrtana prava *b* normalna je na pravu *a*.

IGRAJMO SE OKOMITO

- I
- G
- R
- A
- J
- M
- O
- O K O M I T O
- S
- E

IGRAJMO SE OKOMITO

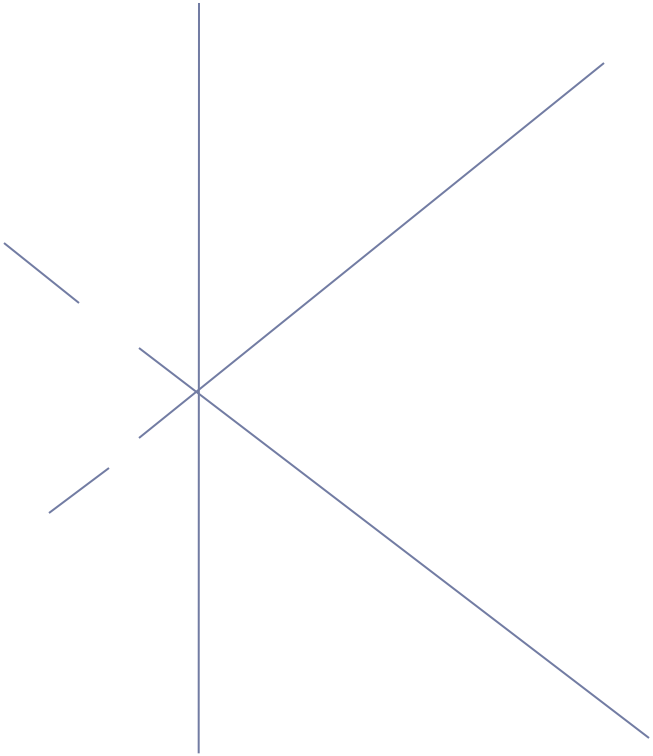

- Da li su prave ukrštene?
- Da li su okomite?

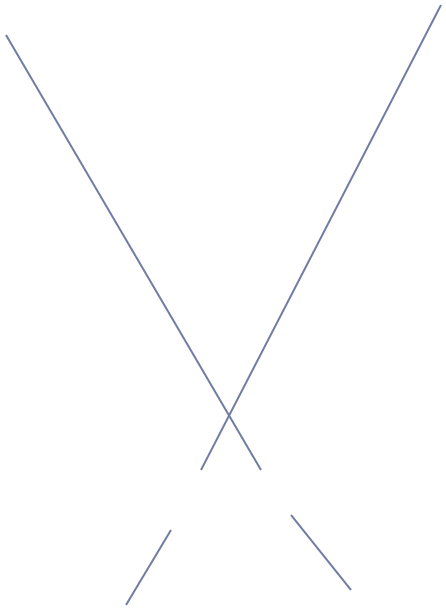

- Da li su prave ukrštene?
- Da li su okomite?

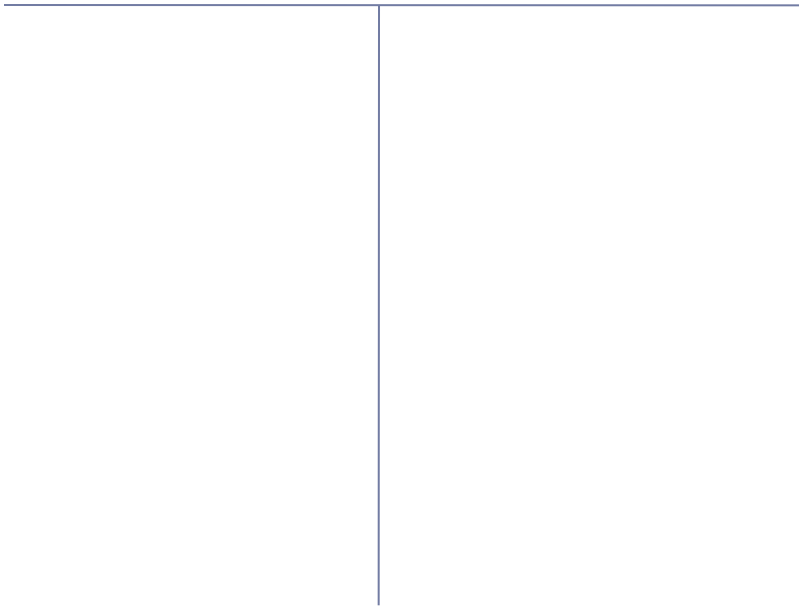

- Da li su prave ukrštene?
- Da li su okomite?

- Hvala na pažnji!

- Hvala vam okomito na vašoj pažnji
- Naučili ste crtati normalnu pravu
- I zato budite važni.

- Nemojte da se desi
- Kao kod zidara neukih
- Umjesto okomito da drže visak
- Oni zidaju kosi zid.

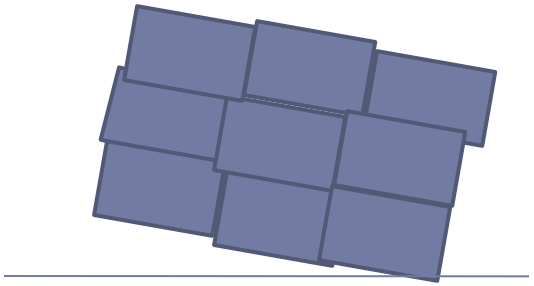